Homework #2

1.

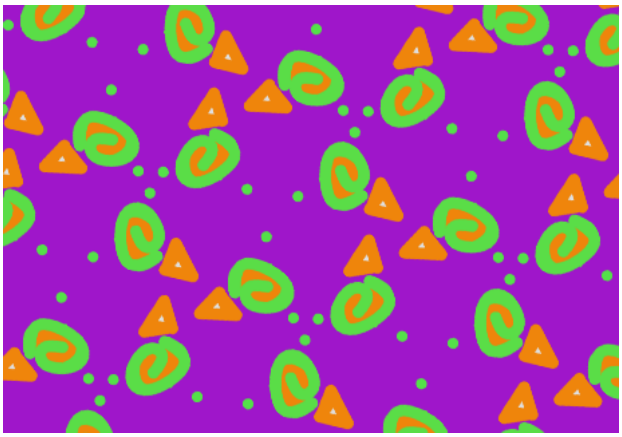

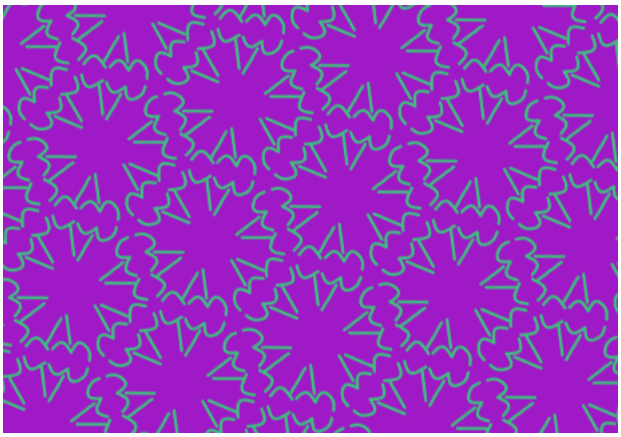

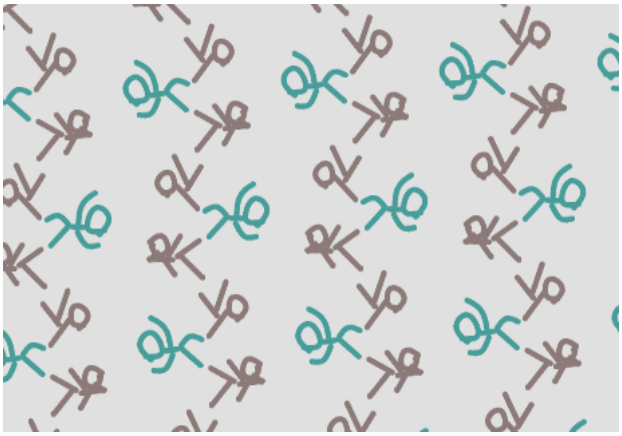

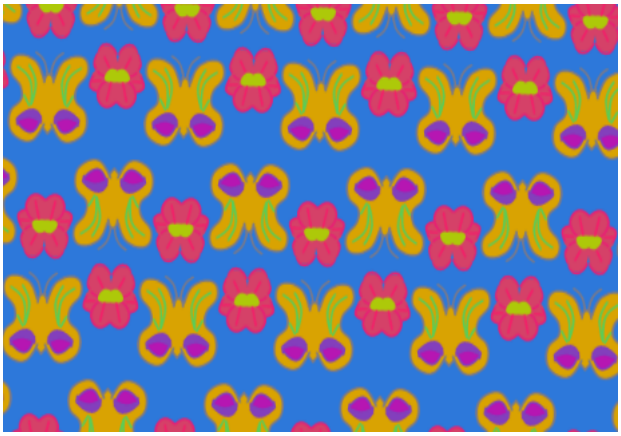

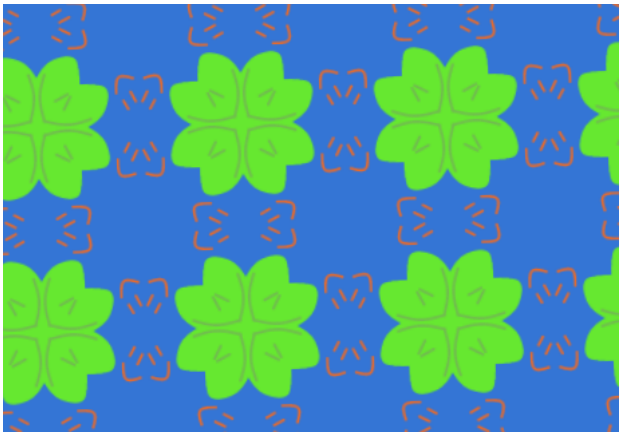

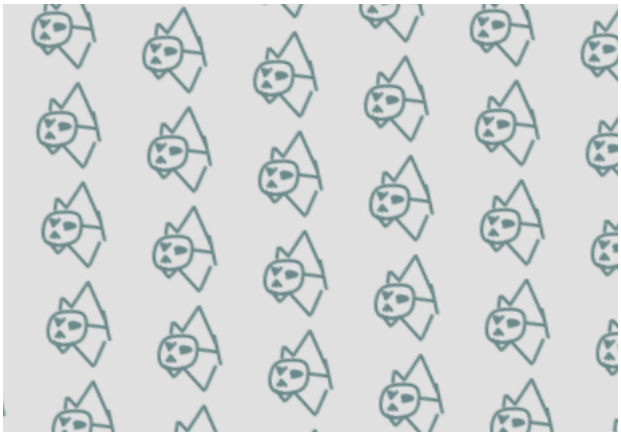

[12] Find the signature for each of the following:

2. [6] If possible, find or create tilings with the following signatures (consider using KaleidoPaint!). If not possible, explain why.

   (a) 3*3

   (b) 4*4

   (c) 632

3. [2] Share something surprising or interesting that you did or learned in this section.